LA GRAN SUMA

Realiza el siguiente ejercicio de suma

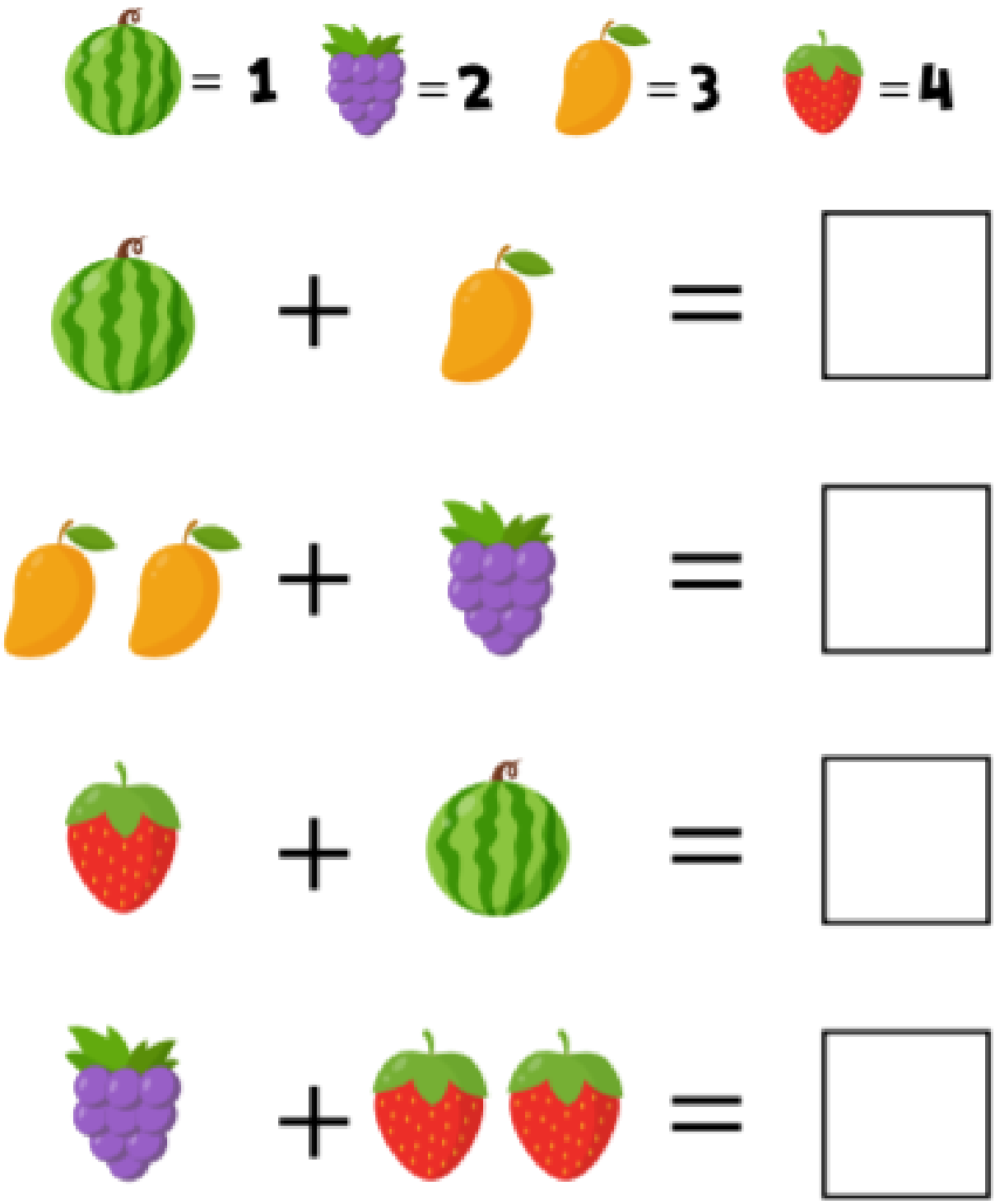

Más recursos en:

www.webdelmaestro.com