Name: _____

Subtraction Watermelons

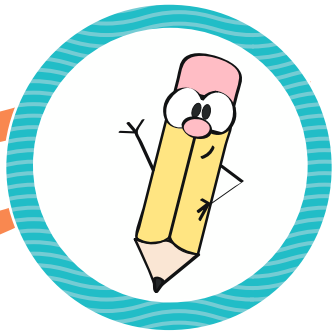

Subtract the numbers inside each watermelon and circle the ones that match up to the number on the top.

15

20-5
10-1
11-2
19-4

17

14-2
19-2
18-1
16-3

19

20-1
19-0
18-5
16-3

16

18-1
19-3
17-5
17-1

14

16-2
18-2
19-1
15-1

education.com

Copyright © 2017 Education.com LLC All Rights Reserved
More worksheets at www.education.com/worksheets

Name: _____

What's The Time?

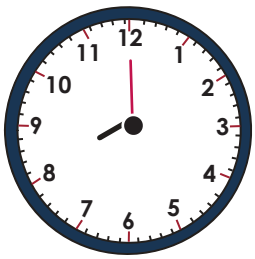

Write the correct time under each clock in the first section. The first one has been done for you.

8:00

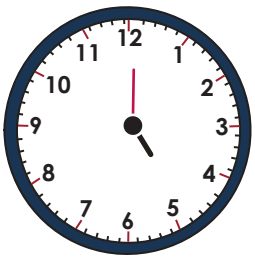

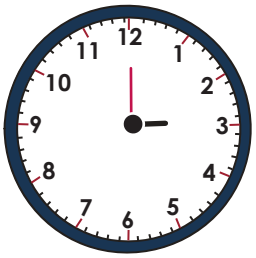

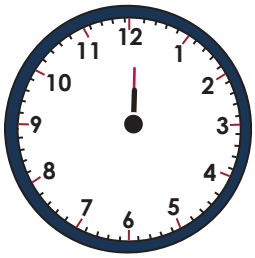

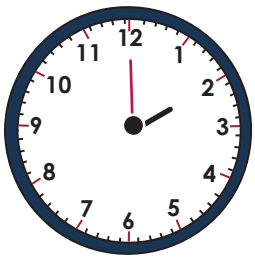

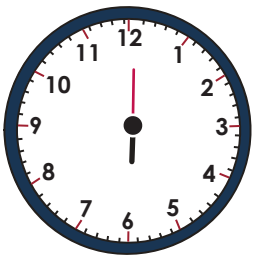

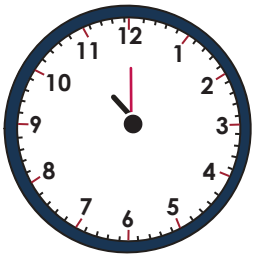

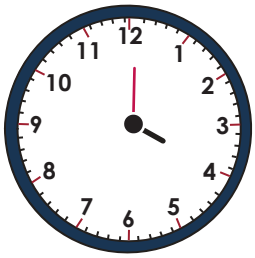

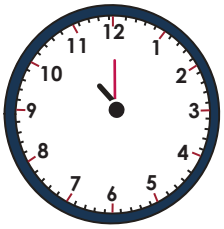

Fill in the hands on the analog clock faces to match the digital time shown. The first one has been done for you.

11:00

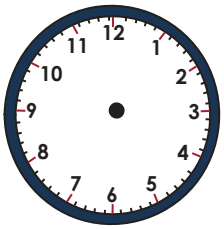

1:00

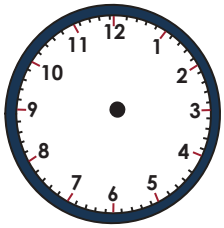

6:00

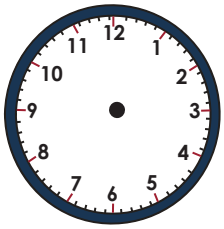

4:00

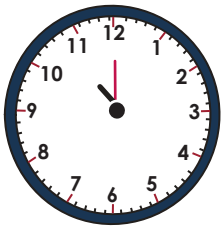

2:00

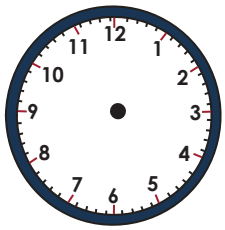

12:00

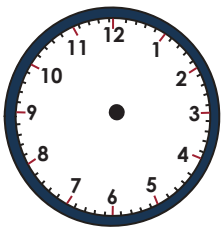

3:00

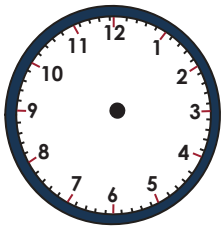

5:00

education.com

Copyright © 2017 Education.com LLC All Rights Reserved
More worksheets at www.education.com/worksheets

Name: _____

Funny Clock Faces

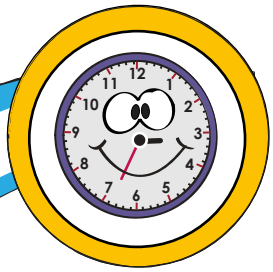

Write the time each clock shows on the lines below each clock.

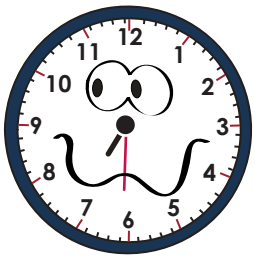

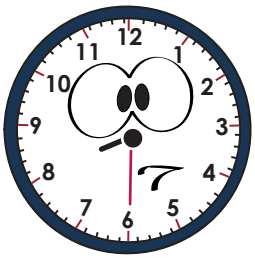

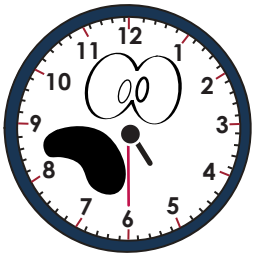

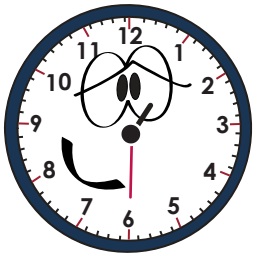

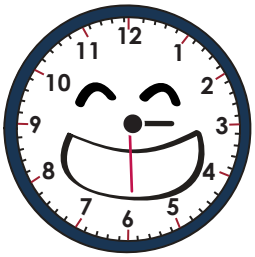

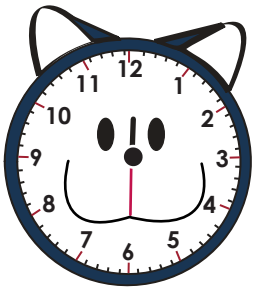

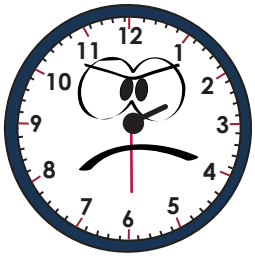

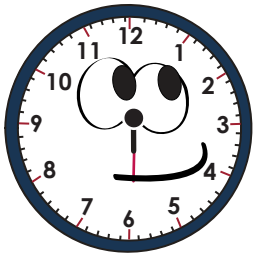

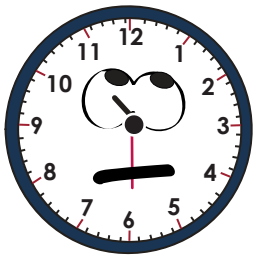

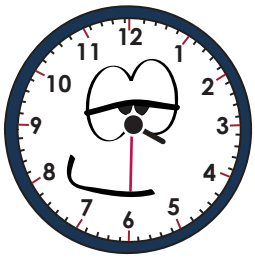

education.com

Copyright © 2017 Education.com LLC All Rights Reserved
More worksheets at www.education.com/worksheets

Name: _____

Ordering by Length

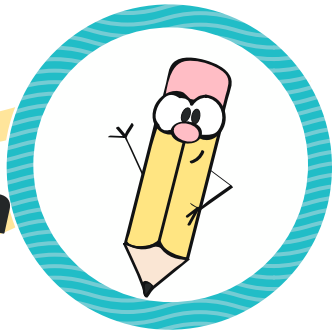

Number each set of three items from 1 to 3, 1 being the shortest and 3 being the longest.

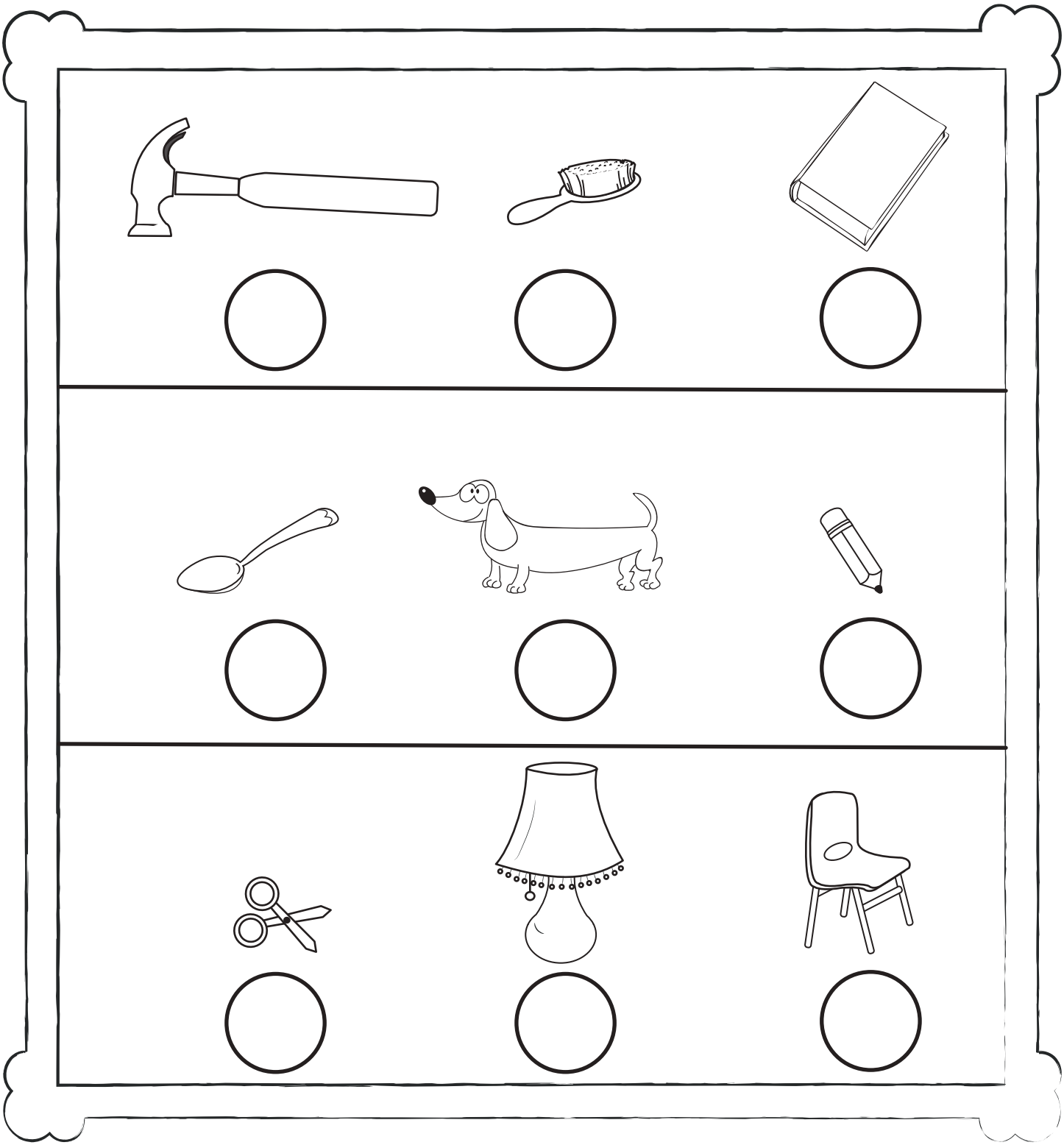

education.com

Copyright © 2017 Education.com LLC All Rights Reserved
More worksheets at www.education.com/worksheets