Nombre: **Fecha:**

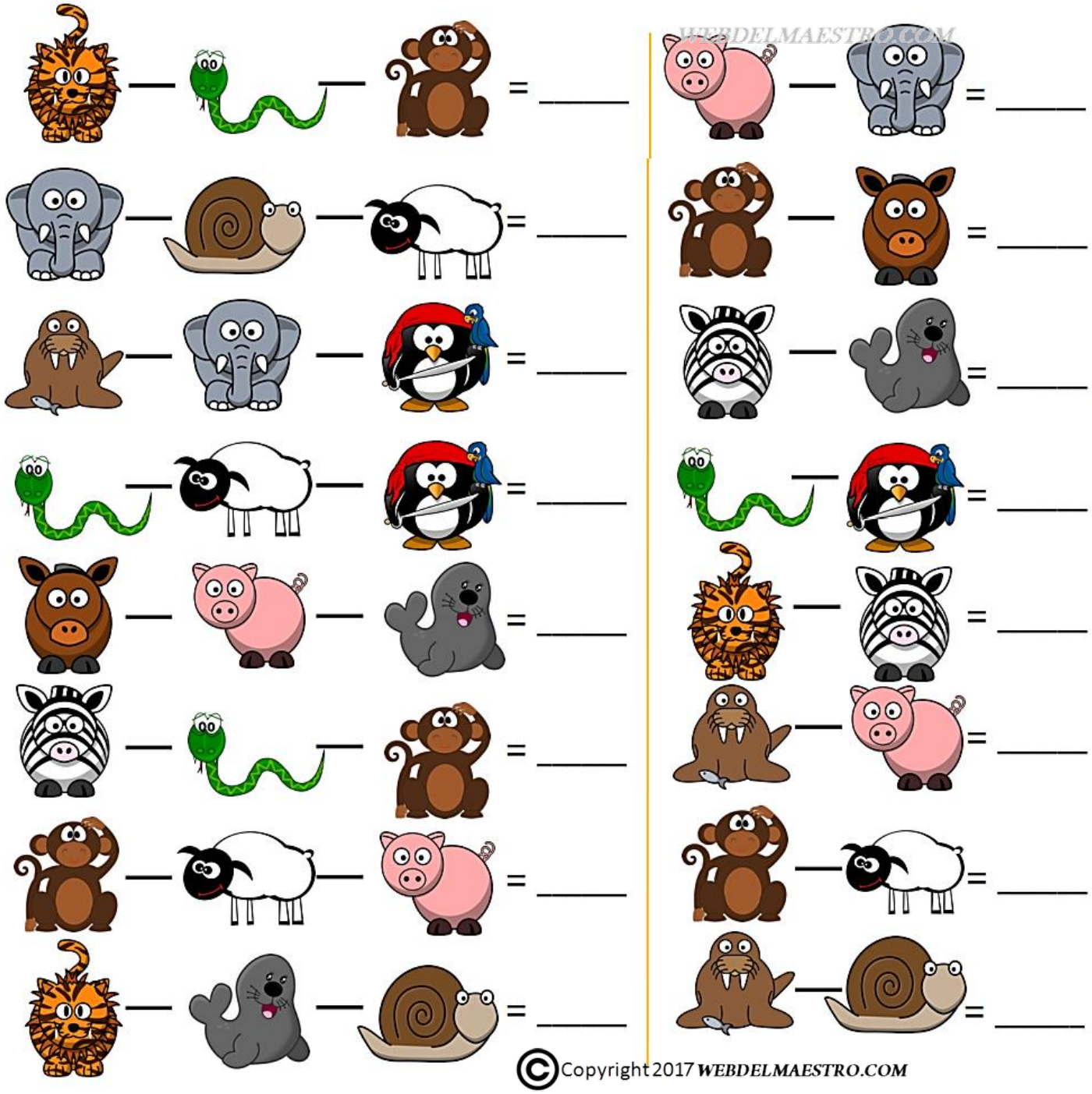

Haz las restas teniendo en cuenta los códigos de cada animal

100	10	500	50	1000	15
20	25	5	250	40	700

© Copyright 2017 WEBDELMAESTRO.COM