Nombre: **Fecha:**

¿Cuántos hay? Completa los números, dibuja y calcula.

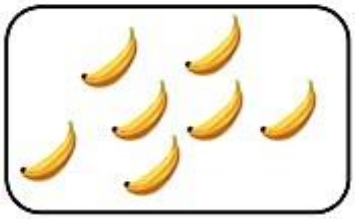
+
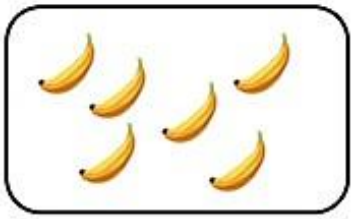
=

____ + ____ = ____

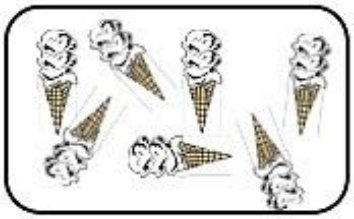
+
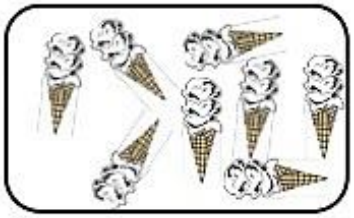
=

____ + ____ = ____

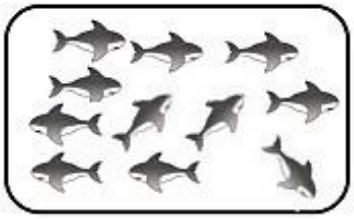
+
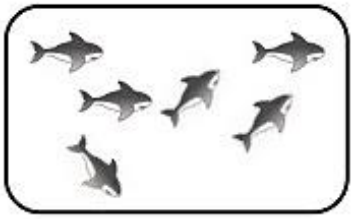
=

____ + ____ = ____

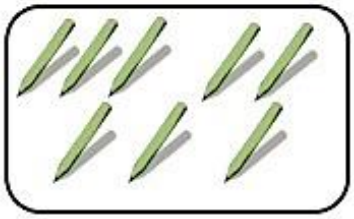
+
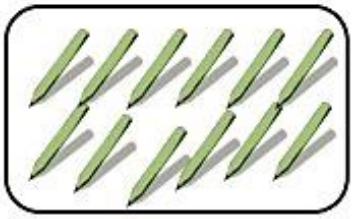
=

____ + ____ = ____

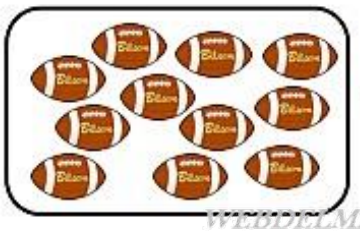
+
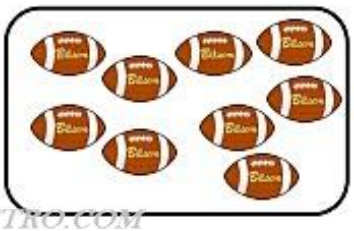
=

WEBDELMAESTRO.COM

____ + ____ = ____

© Copyright 2017 WEBDELMAESTRO.COM